Name _____

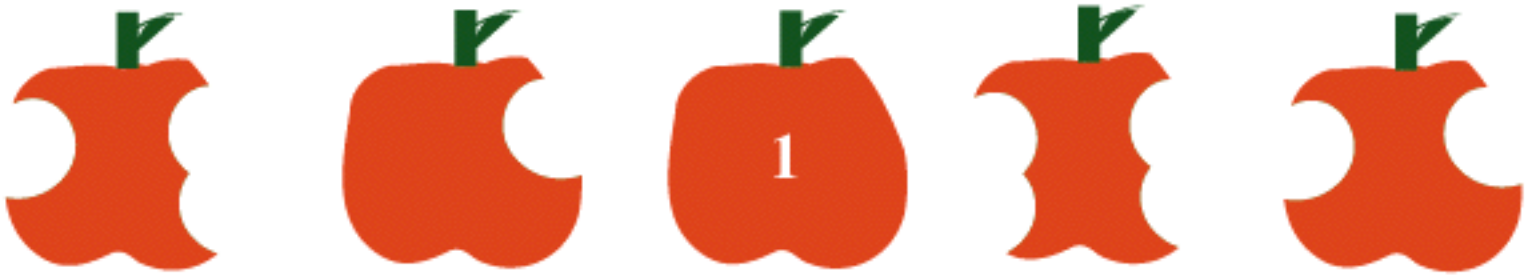

Someone has been eating an apple and drawing a picture after each bite. The pictures have been scrambled. What is the real order of the pictures? Put a number on the apple to tell me where it goes in the order. Tell me why you chose the order.

Name _____

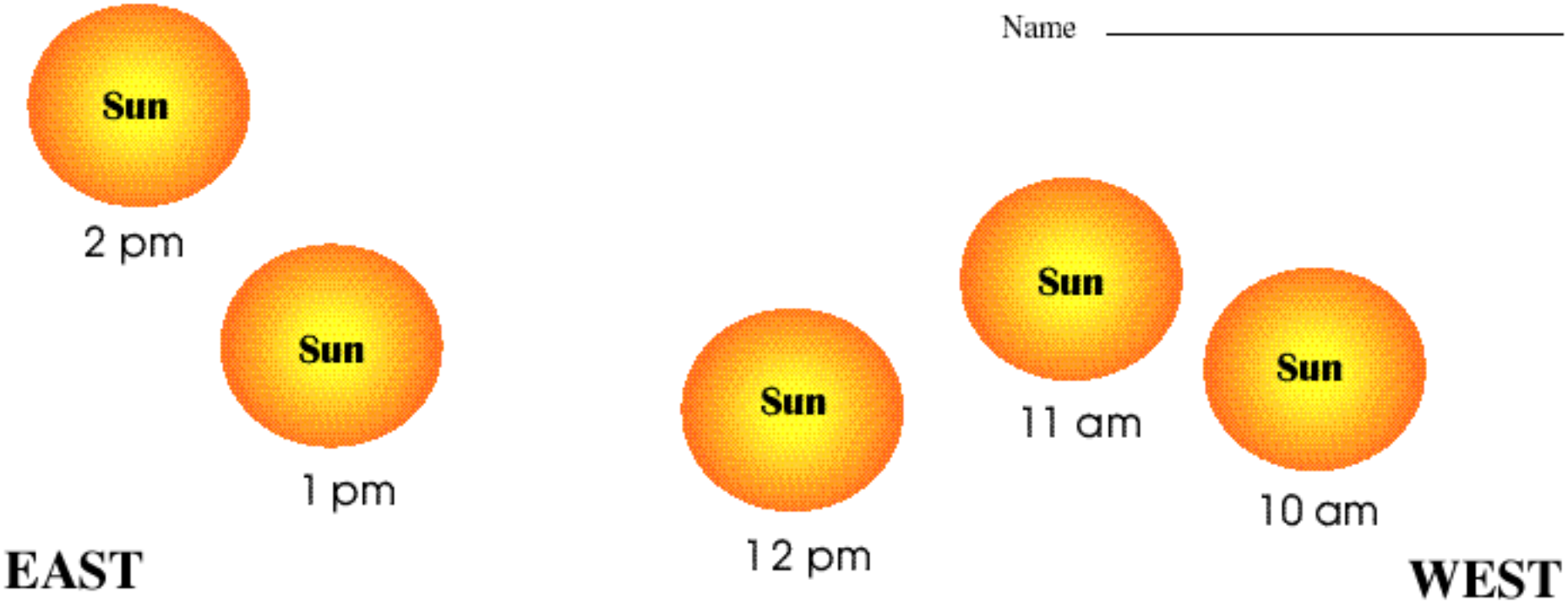

This is a drawing someone made up for Hello, Sun.
How many different things can you
find wrong with this drawing?

Where is the shadow?

NAME _____

For the first two boxes, draw the shadow cast by the house or tree in the sunlight.

For the next two boxes, draw in your own Sun.
Then draw the shadow cast by the house or tree in the sunlight.

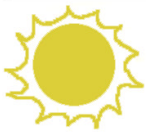

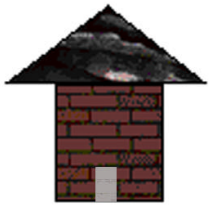

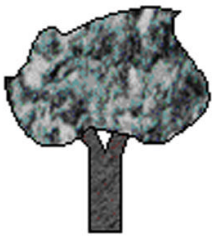

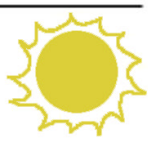

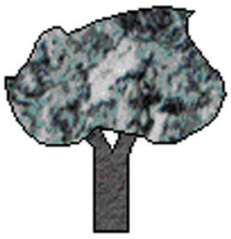

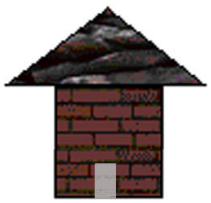

Name_____

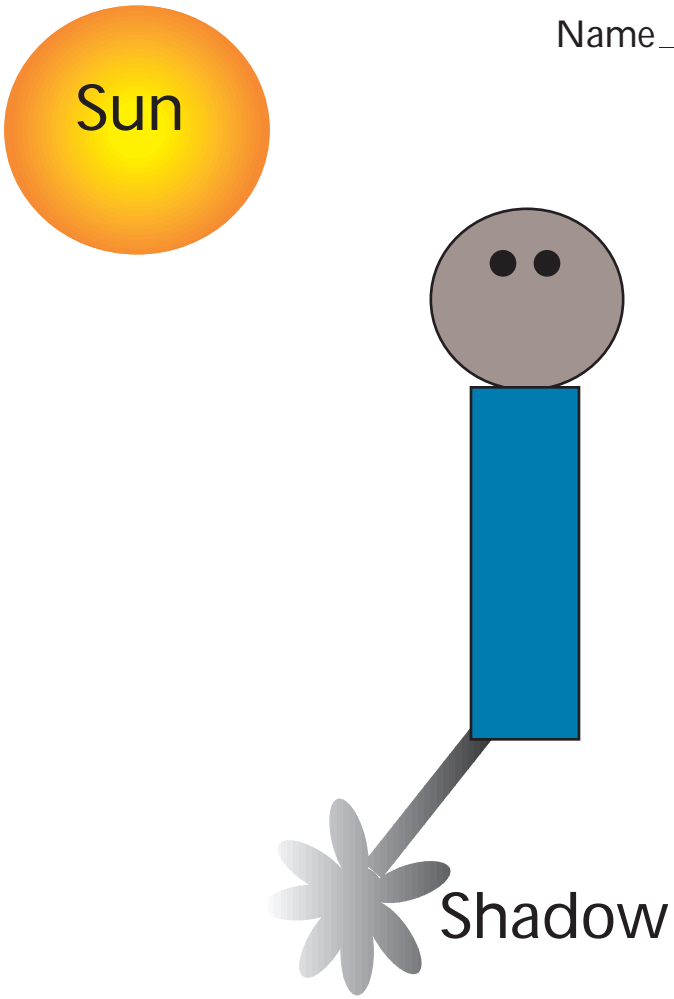

What is wrong with this picture? Why?

Name_____

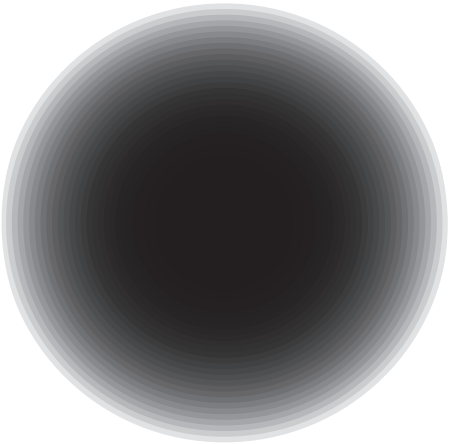

Make this shadow appear below by using the shapes in front of you and a flashlight. How many shapes can make this shadow? Why is this so?

This is a Stickup!

Name _____

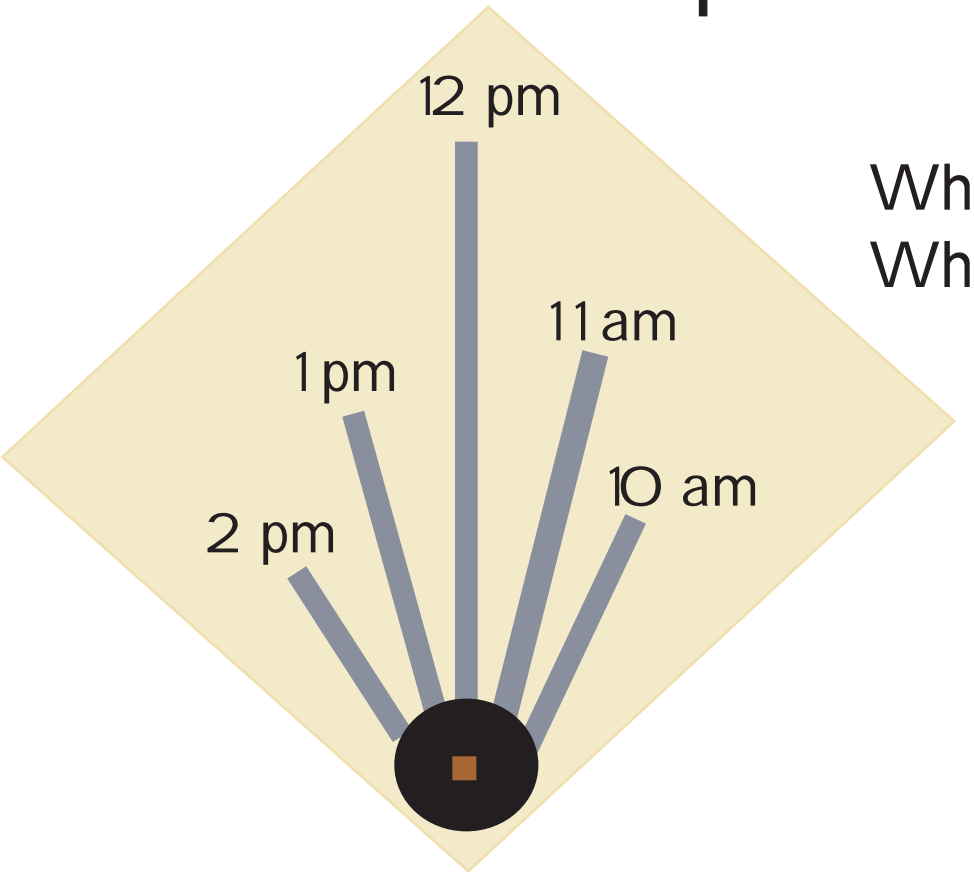

What is wrong with this picture?
Why?

Name _____

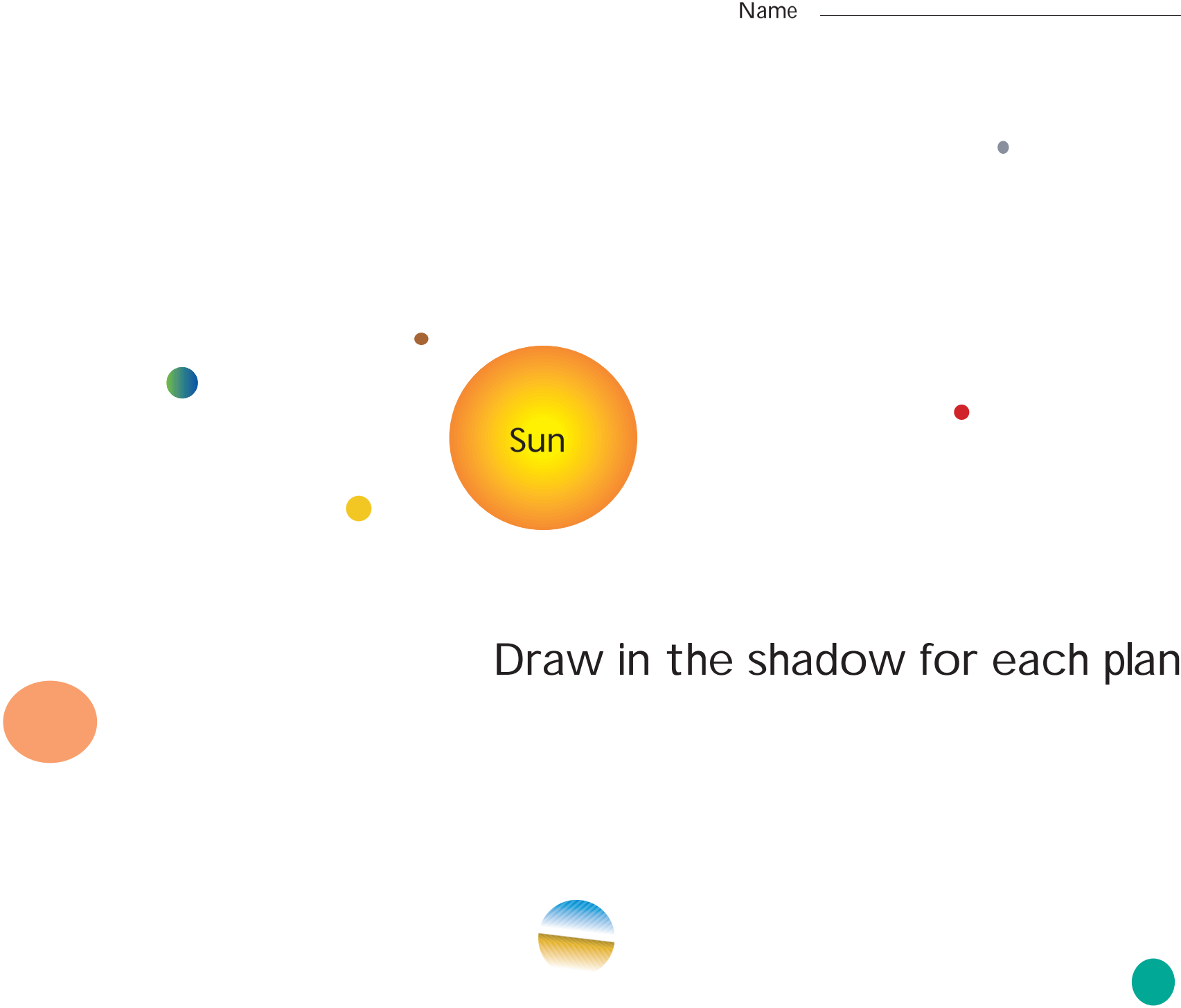

Draw in the shadow for each planet.

Name _____

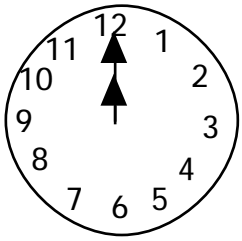

12 Noon
Boston

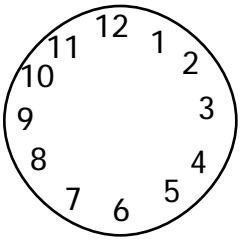

San Franciso

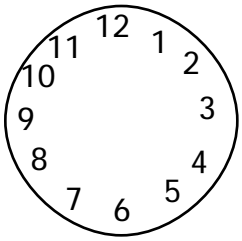

London

If it is 12 noon in Boston, Massachusetts, what time is it in the other two cities? Draw in the hands of the clock and write in the time. Use the space below for your math.

Name_____

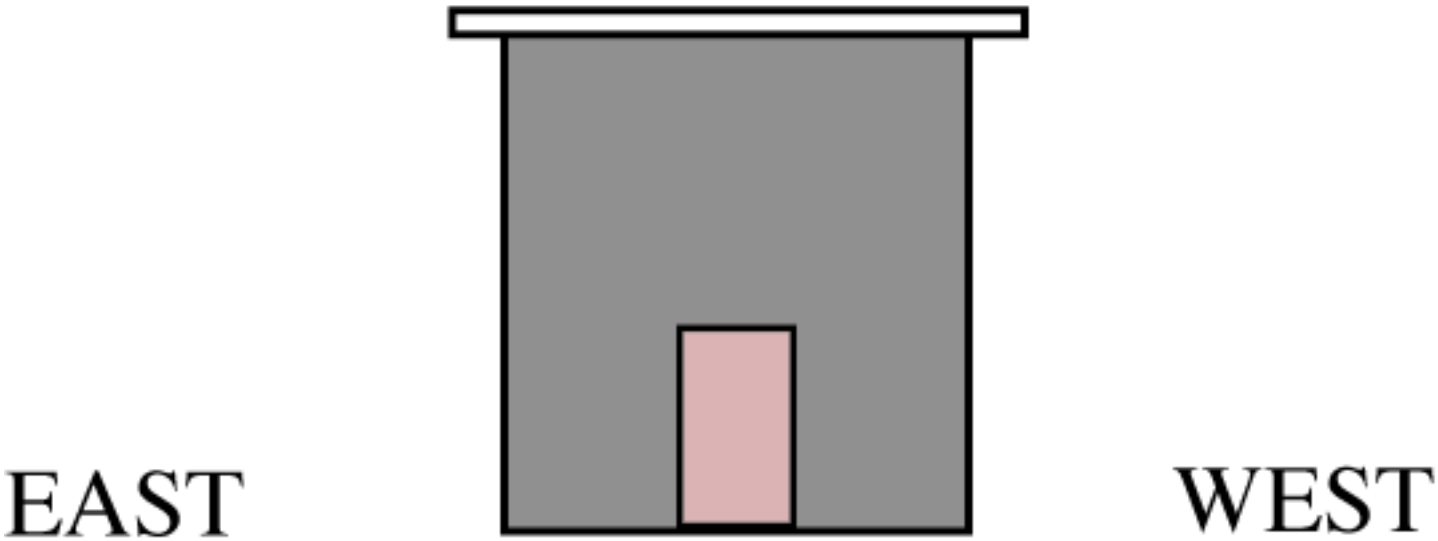

In what ways would you change this roof to make the roof stay very warm most of the day? Why?

Name _____

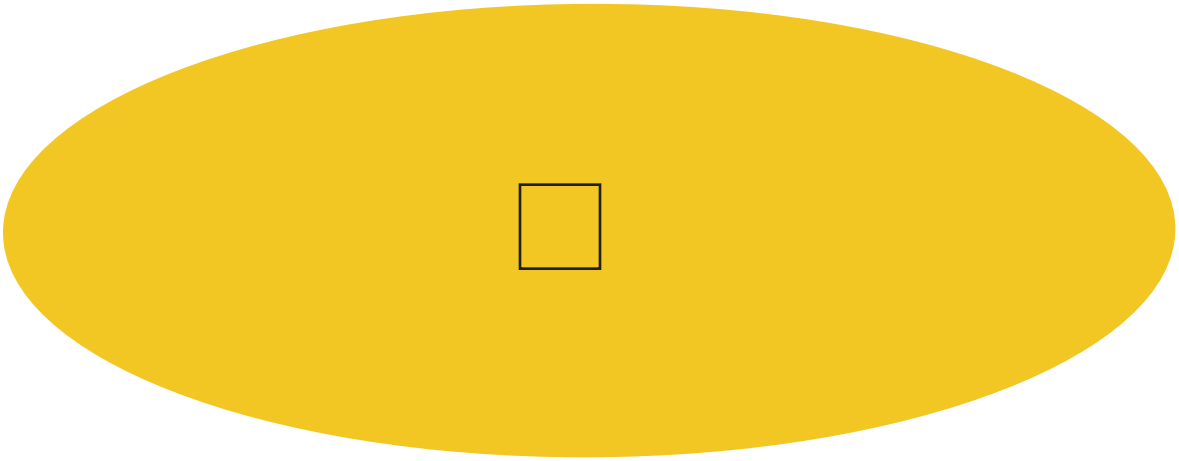

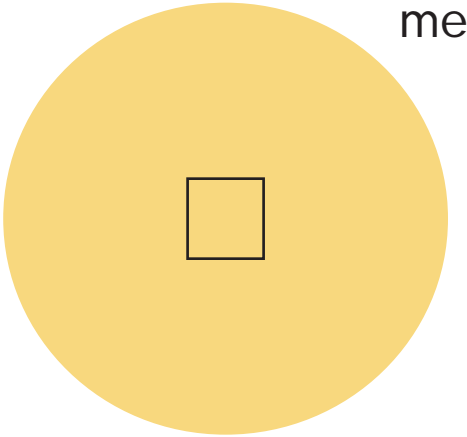

Using a flashlight, how can you make these shapes? Tell me about the amount of light hitting each square.